la struttura del marchio

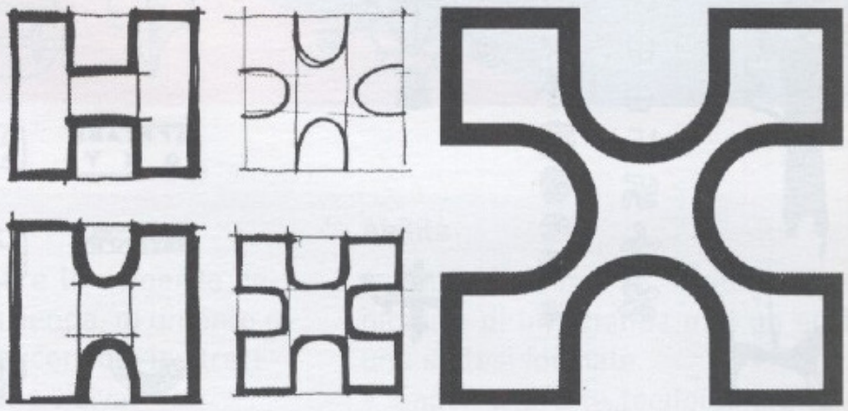

1.10 Sviluppo di un marchio attraverso la rielaborazione della lettera H (Alfred Hohenegger).

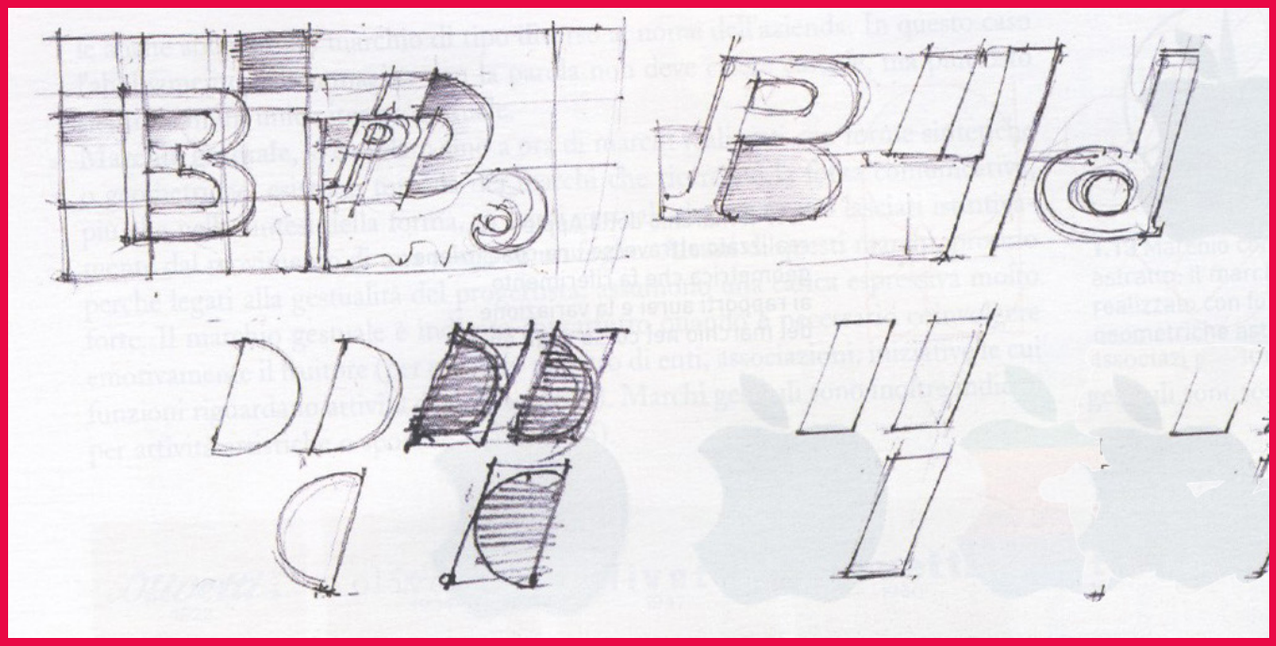

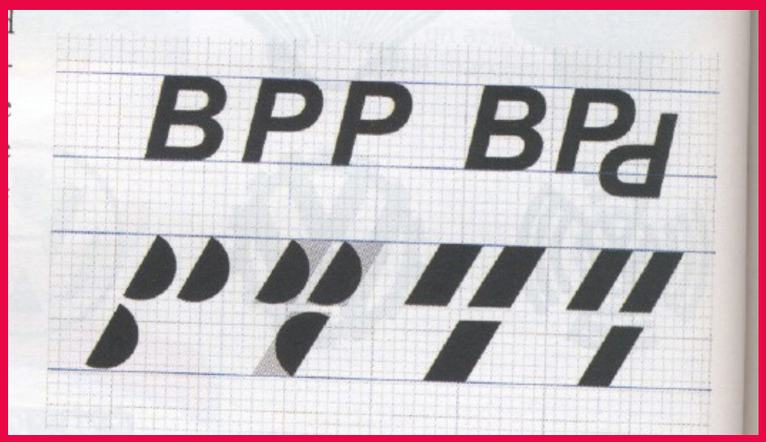
BPP BPd

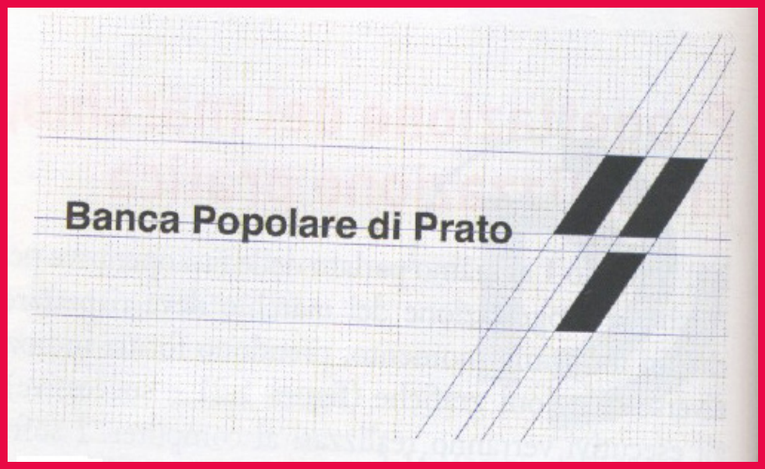
Banca Popolare di Prato

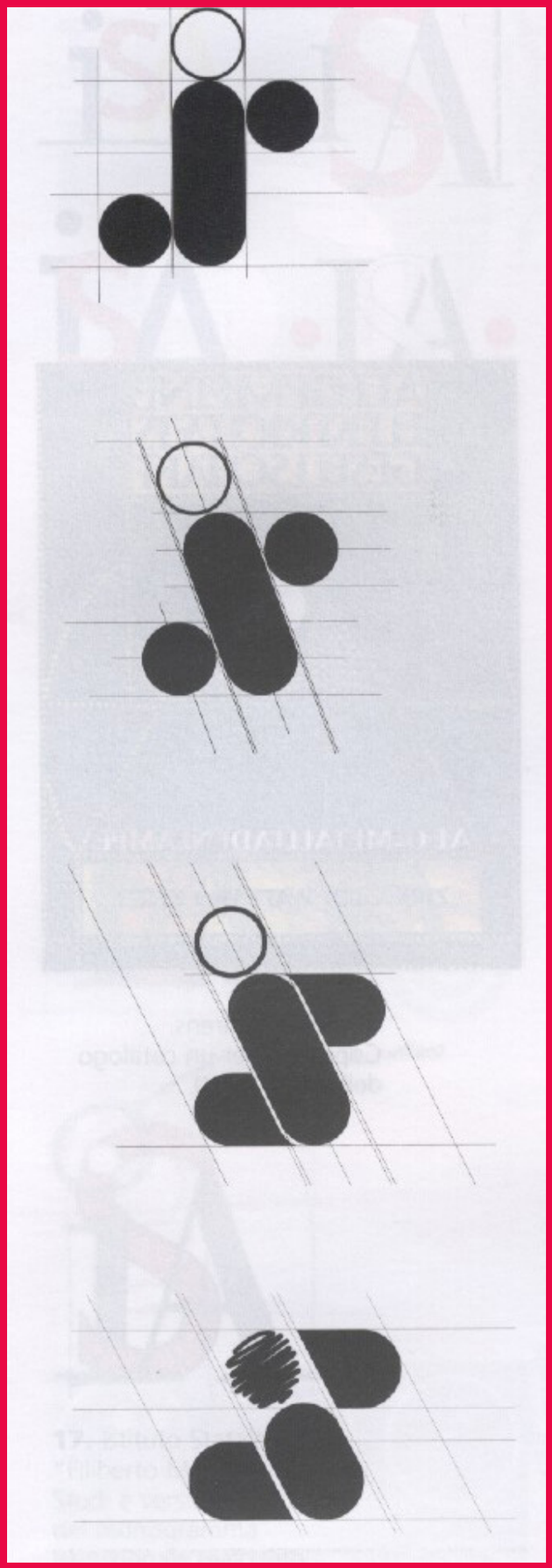

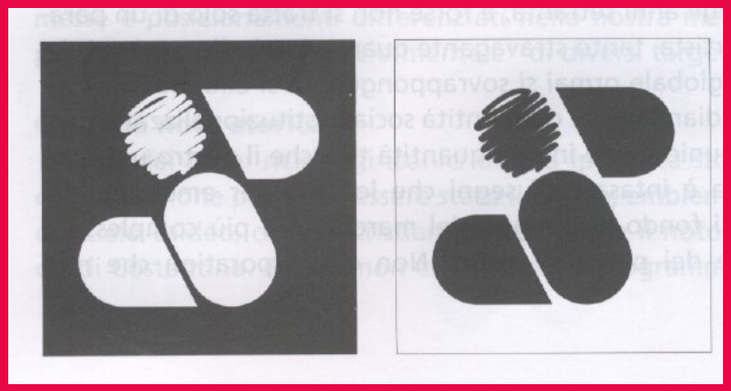

immaginazione e sistemi, Roma, di Terzo Taddei

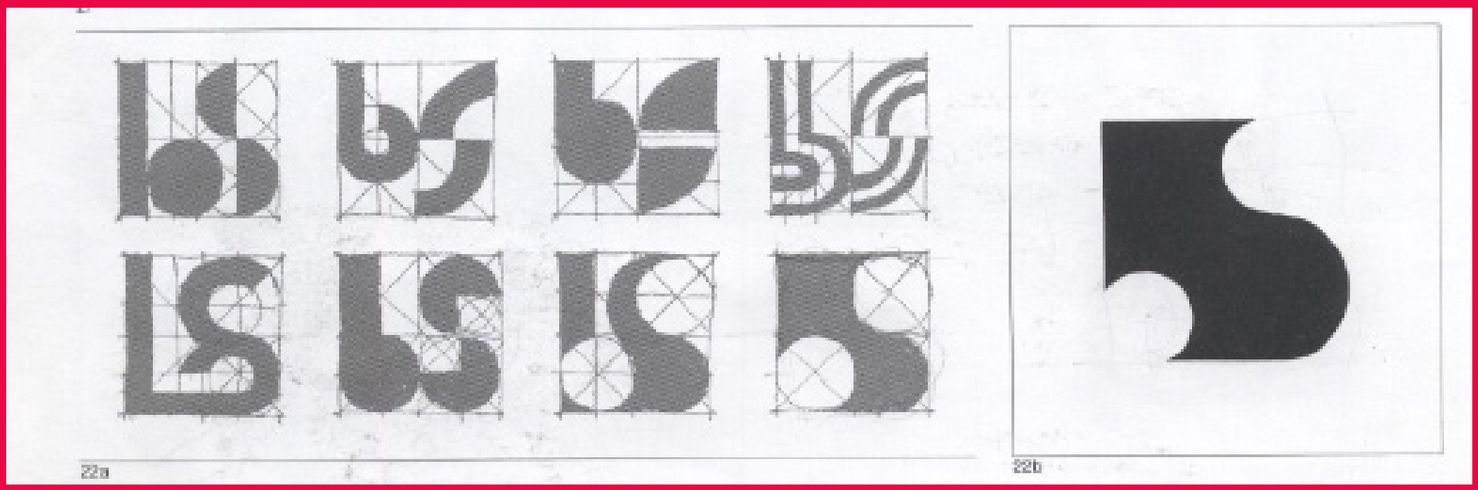

22a 22b

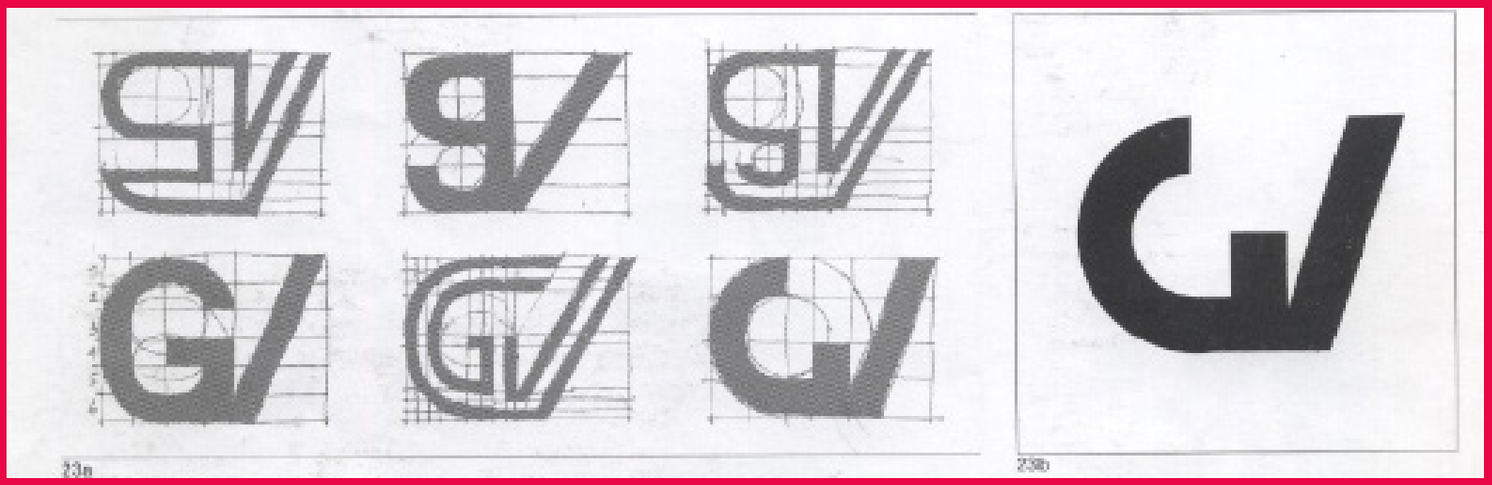

23a 23b

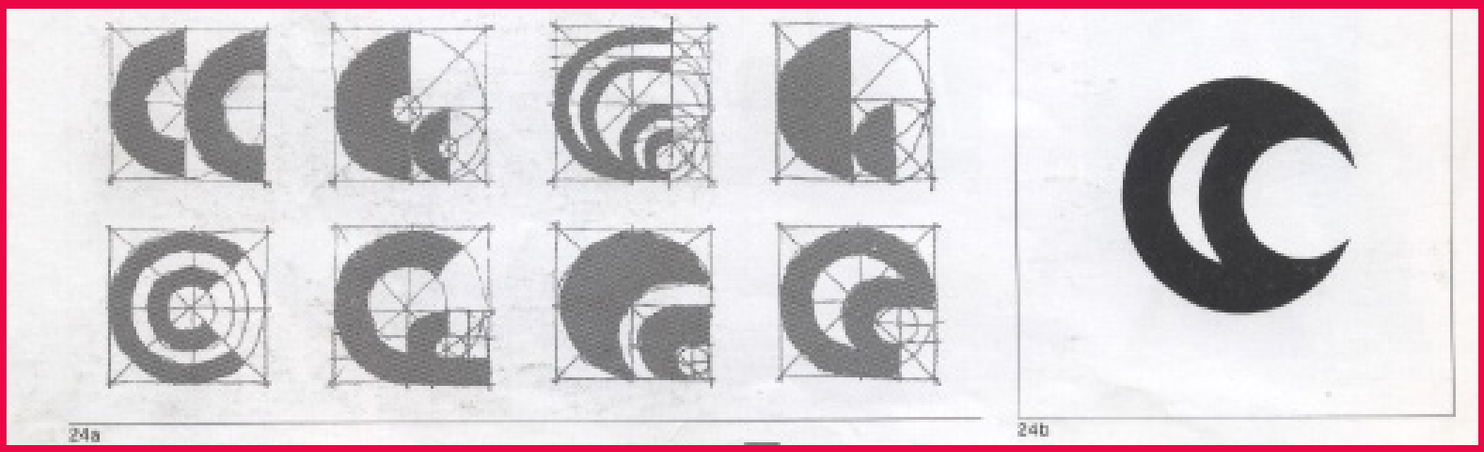

24a 24b

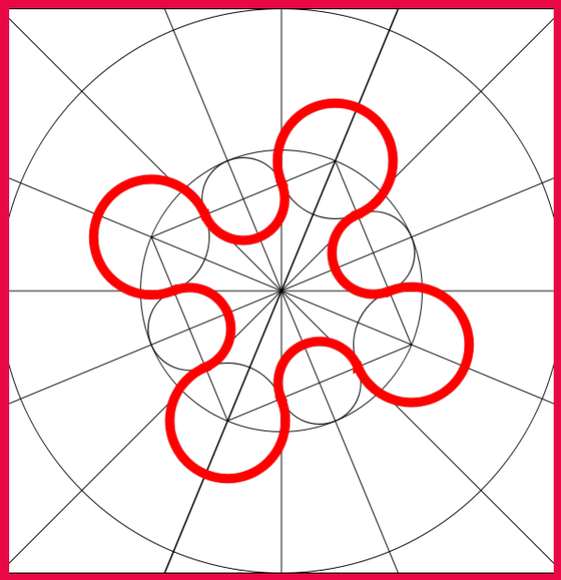

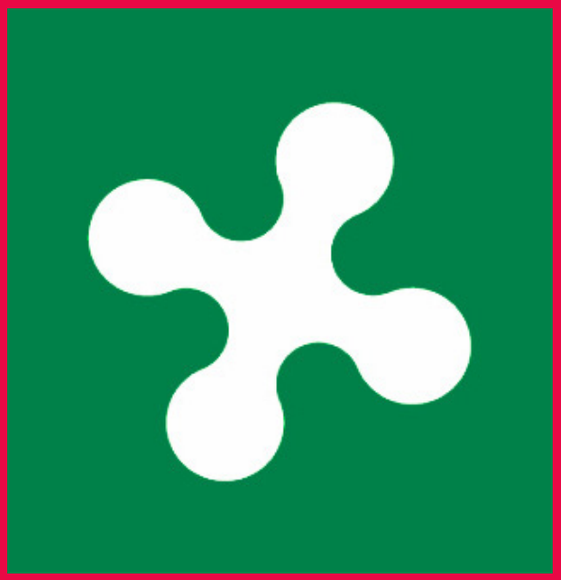

REGIONE LOMBARDIA

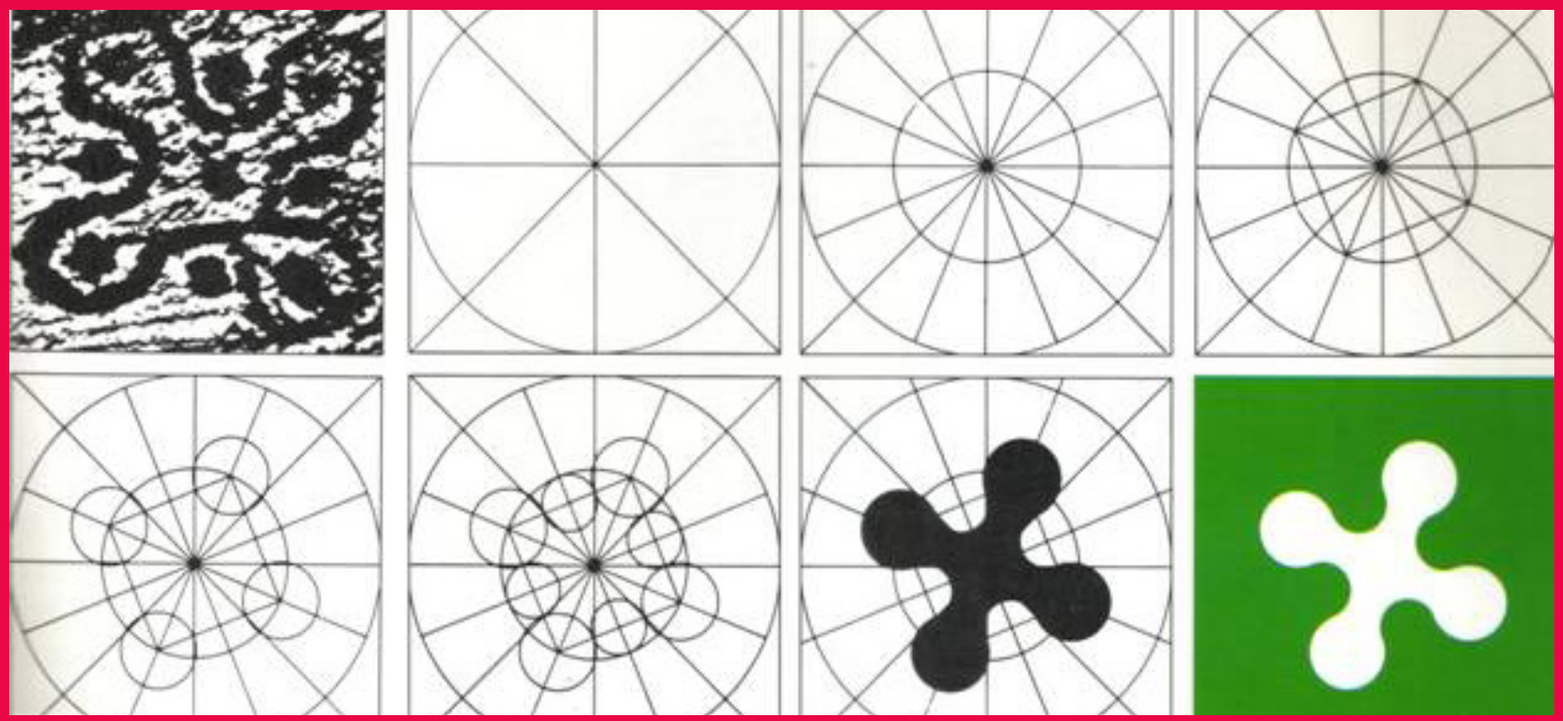

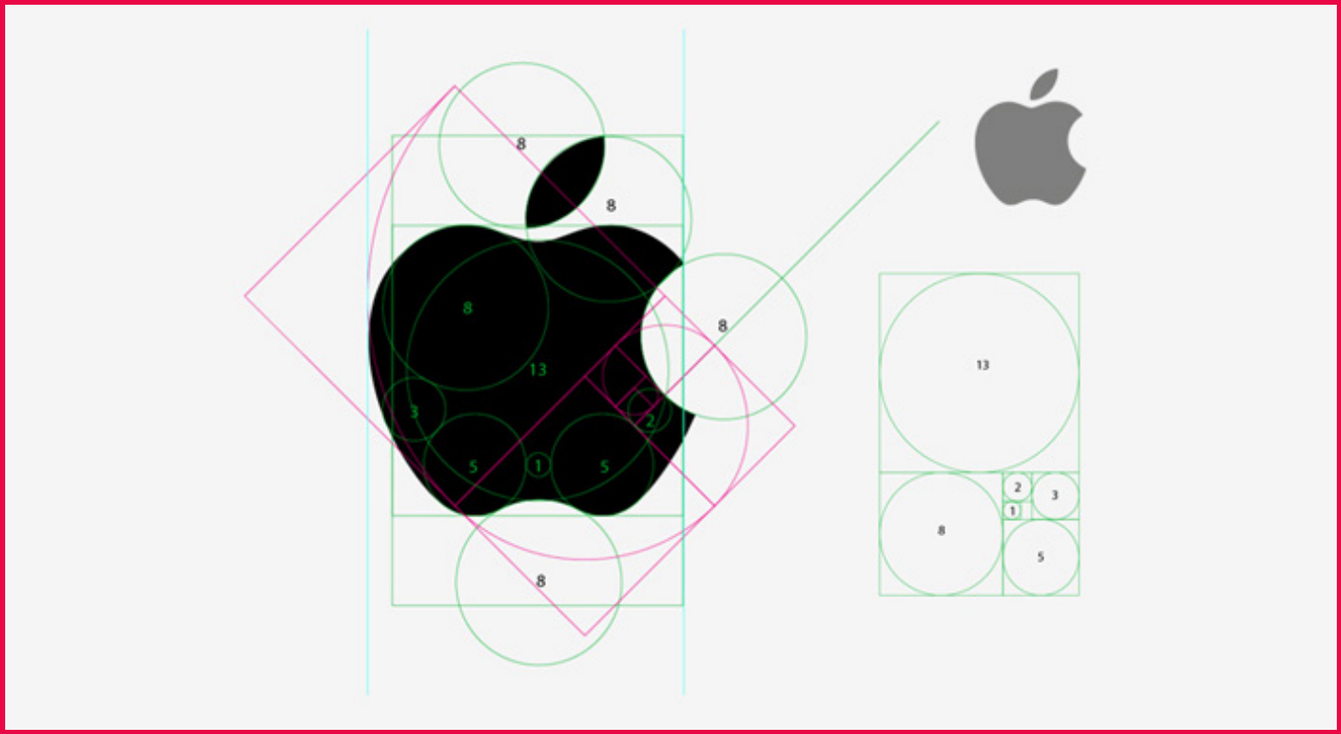

APPLE

WIND

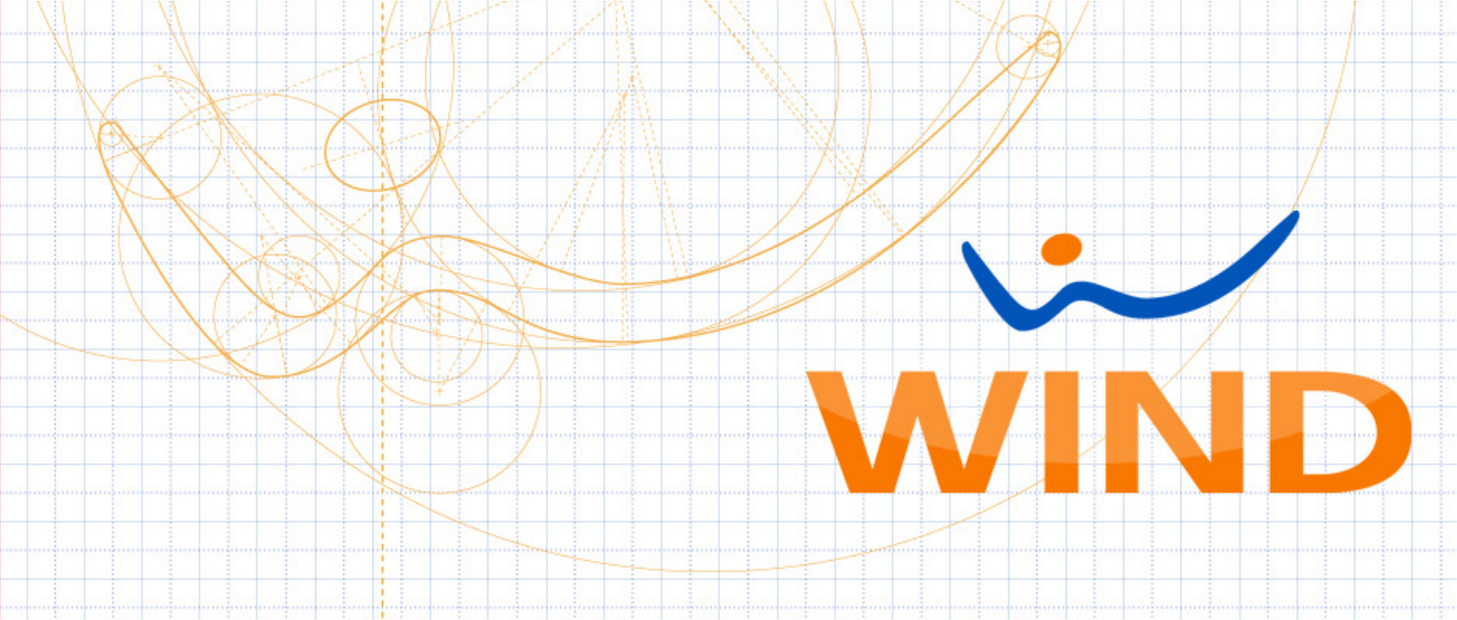

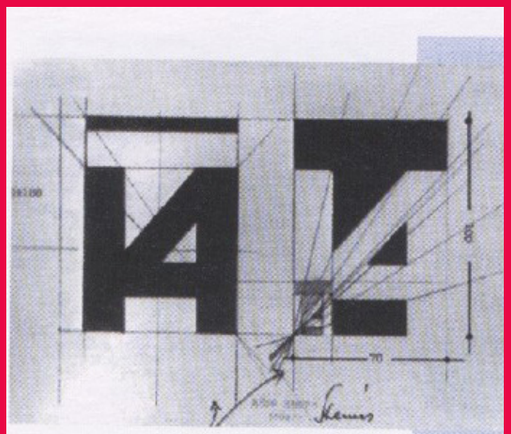

Sopra: studi per il marchio della XIV Triennale di Milano. Albe Steiner, 1968.

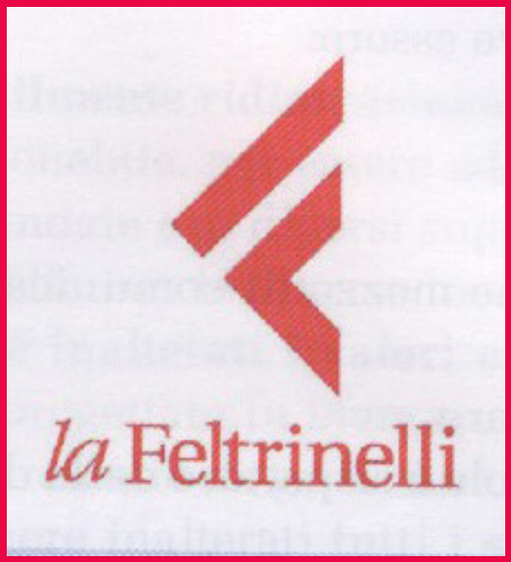

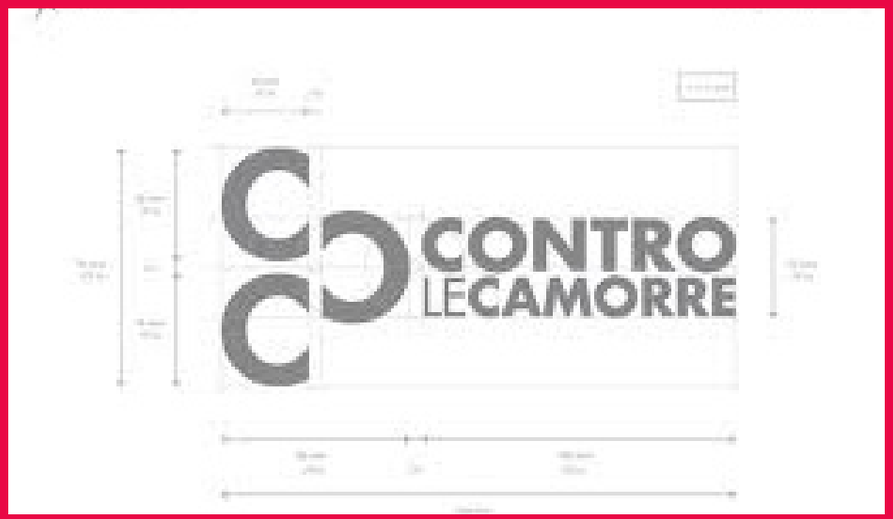

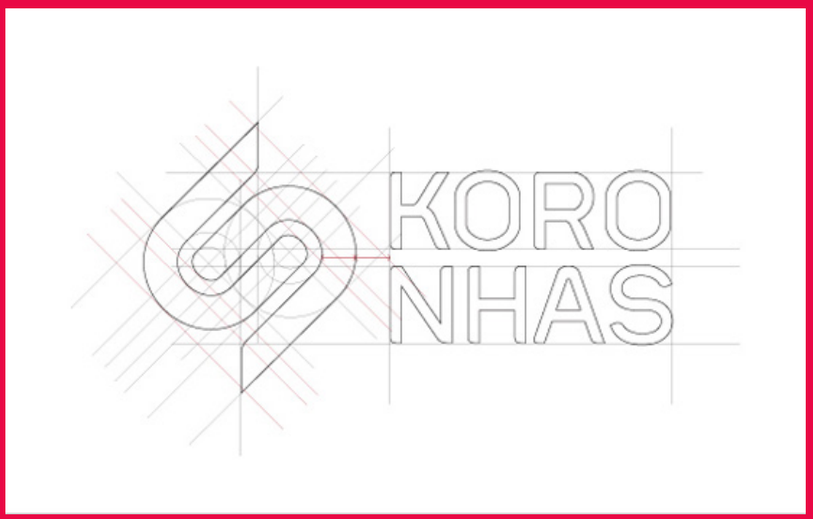

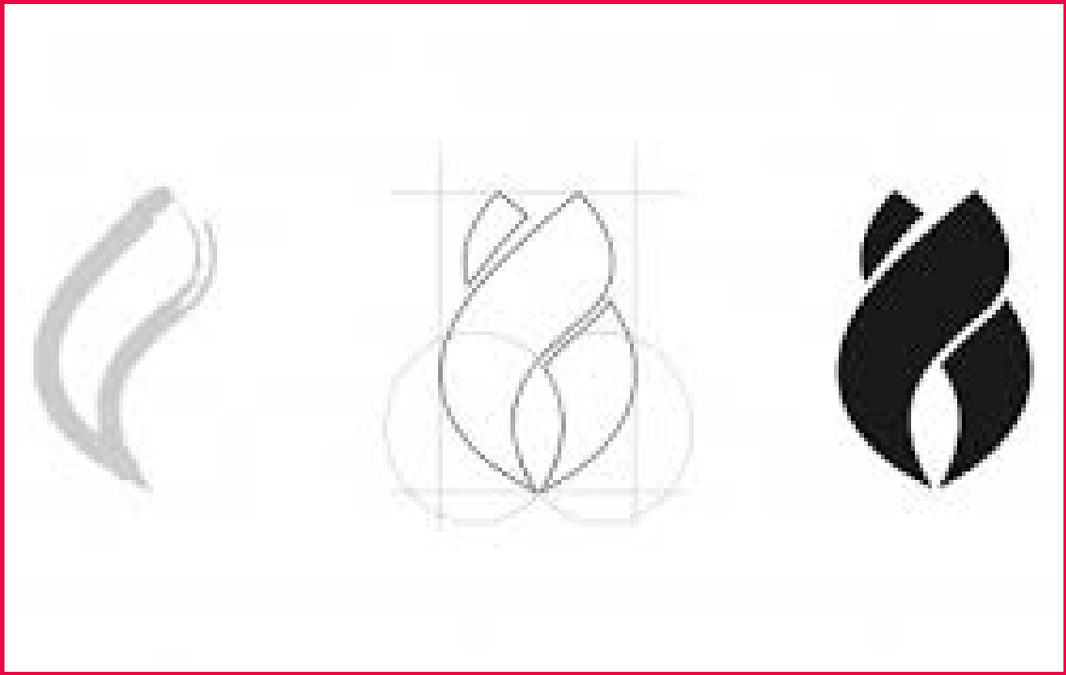

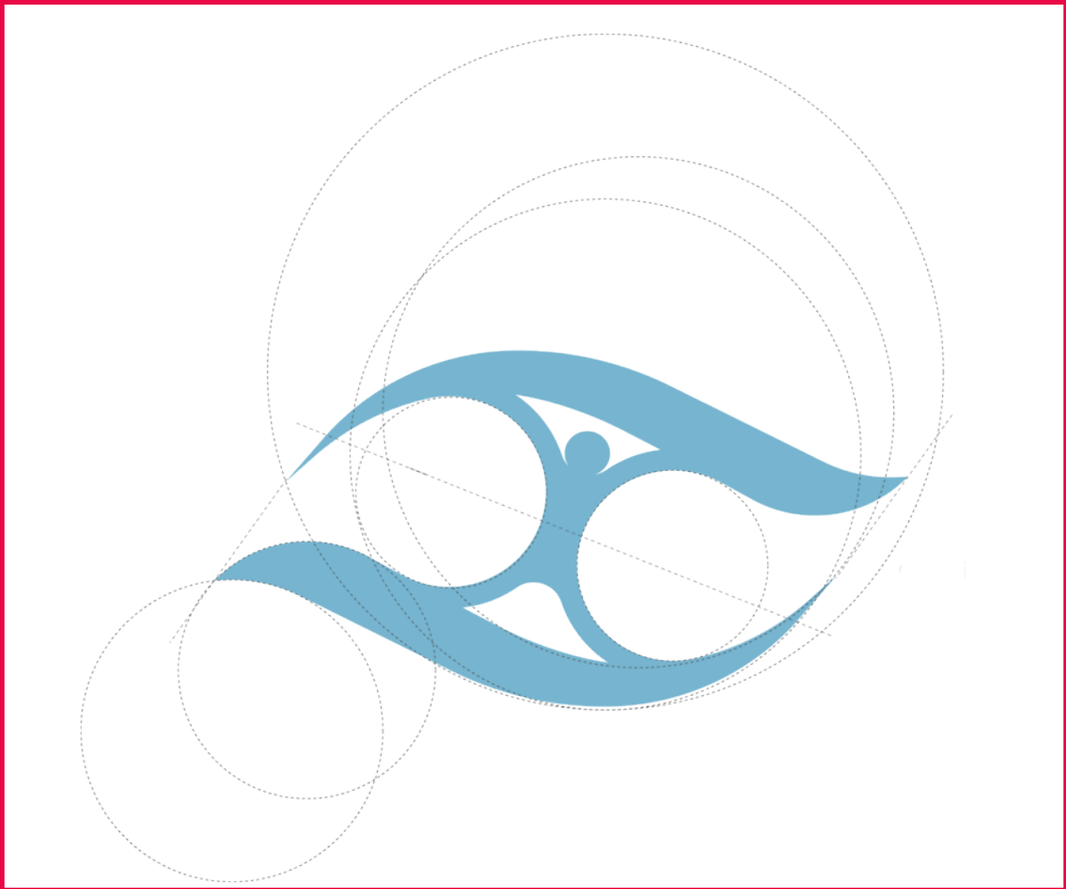

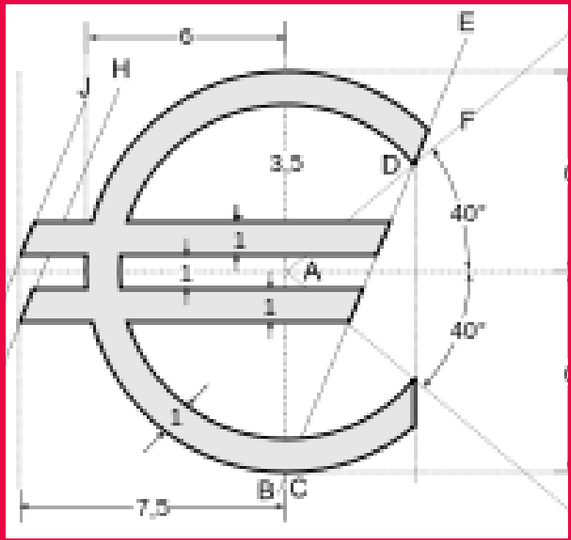
6
E
H
J
F
3,5
D
40°
1
1
A
1
40°
1
B
C
7,5

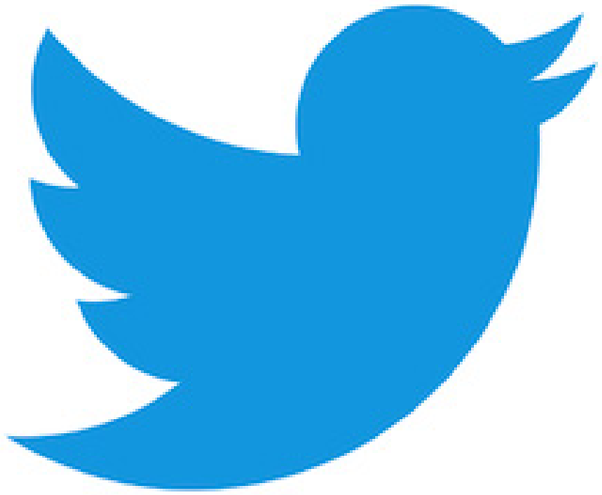

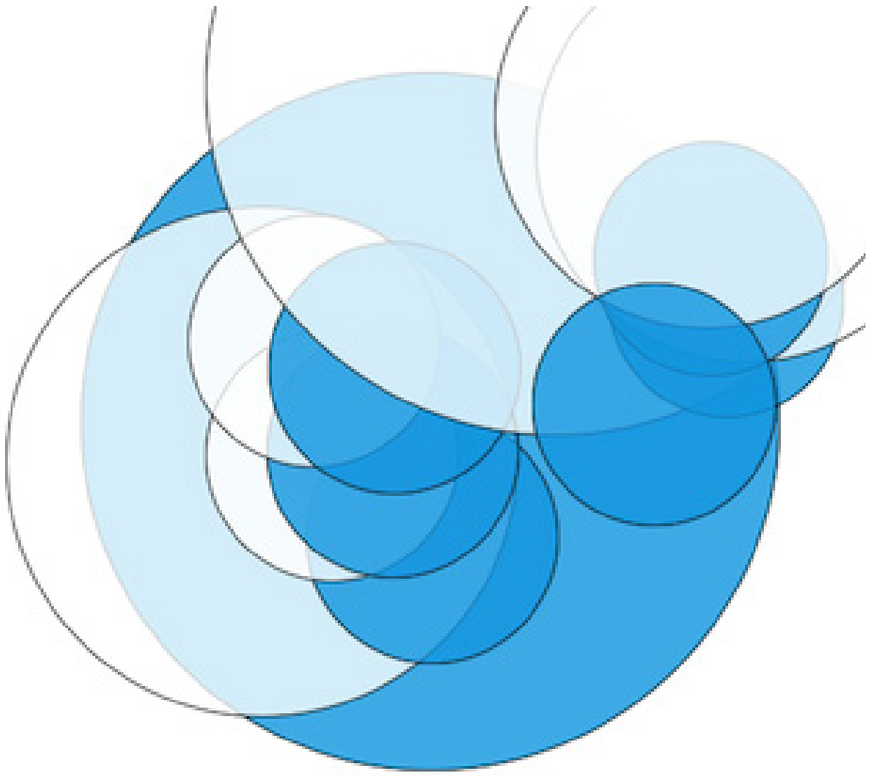

TWITTER

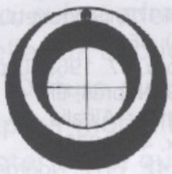
50

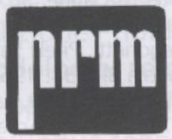

57

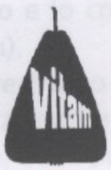

64

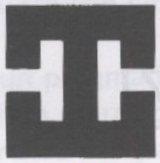
70

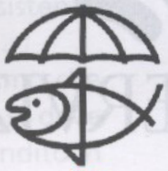
77

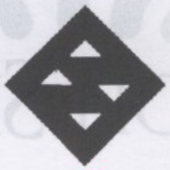
84

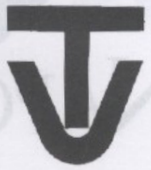
90

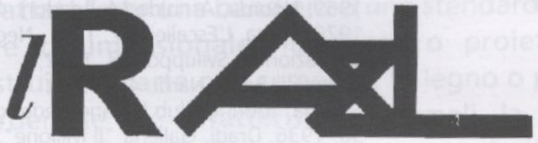
51

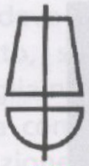
58

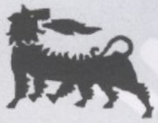
71

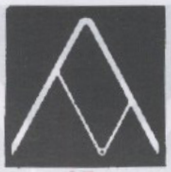
78

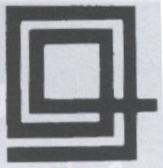
85

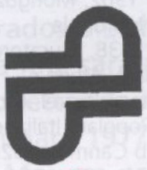
91

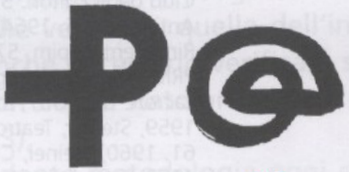
52

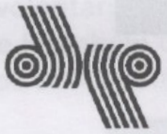
59

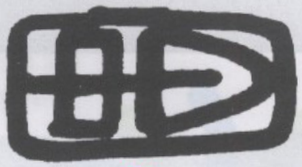
65

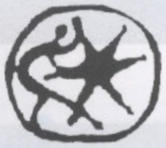
72

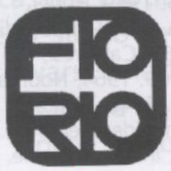

79

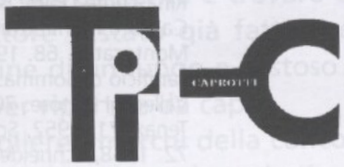
92

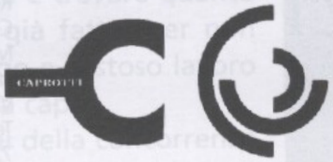

53

60

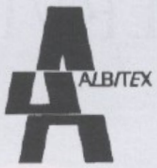

66

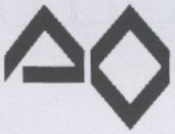
73

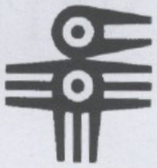
80

86

93

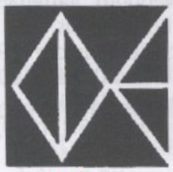
54

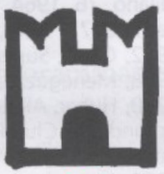
61

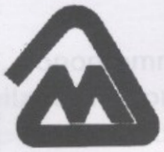
67

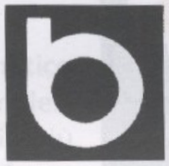
74

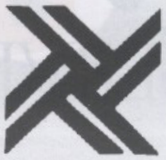
81

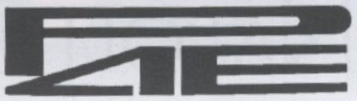
87

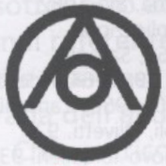
55

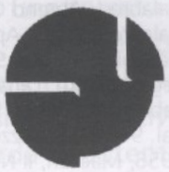
62

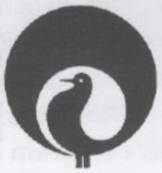
68

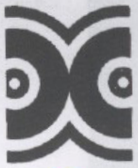
75

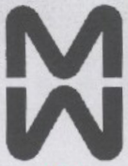
82

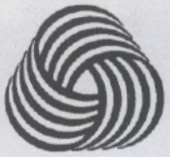
88

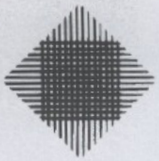
94

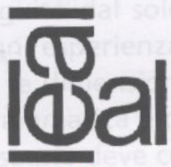

56

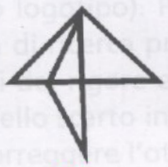
63

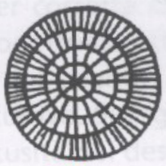
69

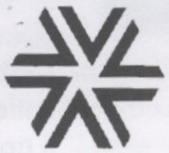
76

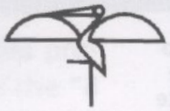
83

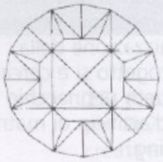
89

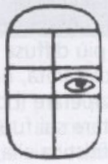
95

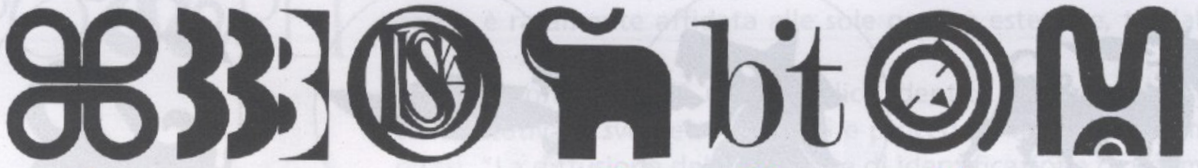

1 8 15 22 29 36 43

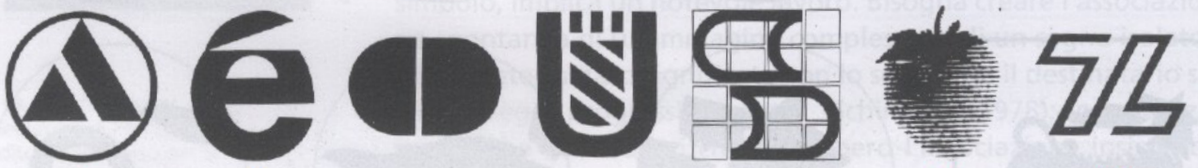

2 9 16 23 30 37 44

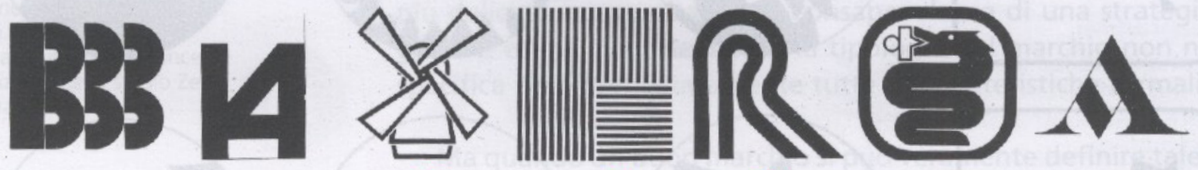

3 10 17 24 31 38 45

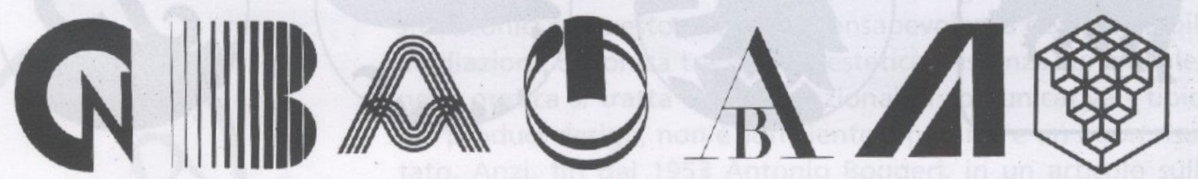

4 11 18 25 32 39 46

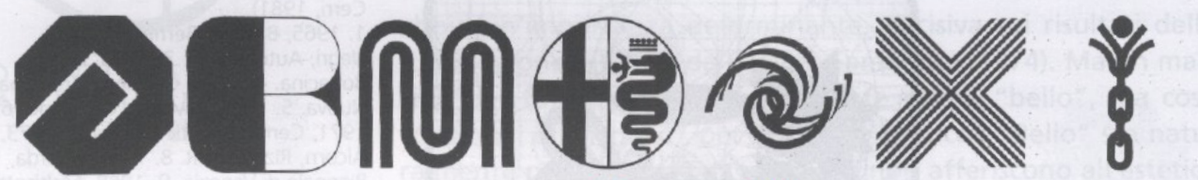

5 12 19 26 33 40 47

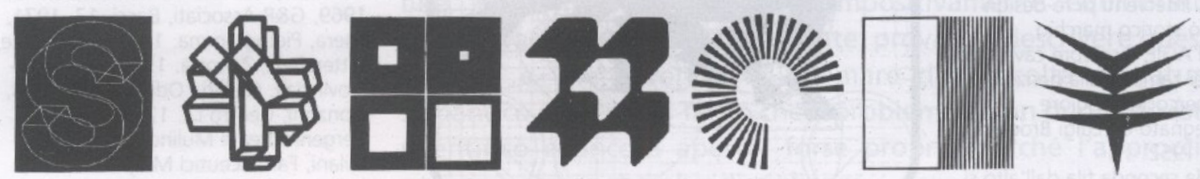

6 13 20 27 34 41 48

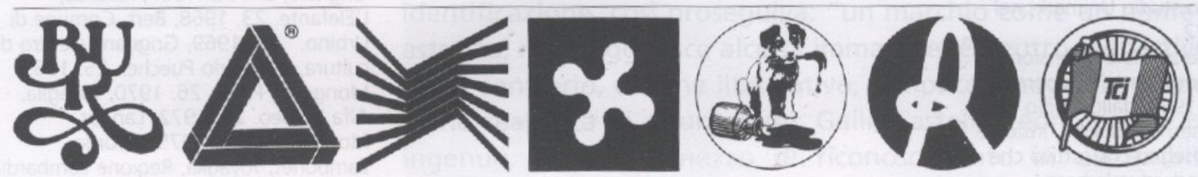

7 14 21 28 35 42 49

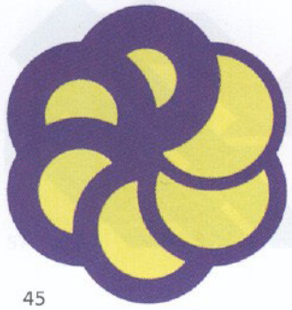

45

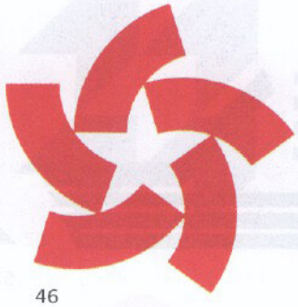

46

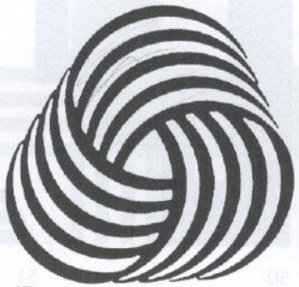

47

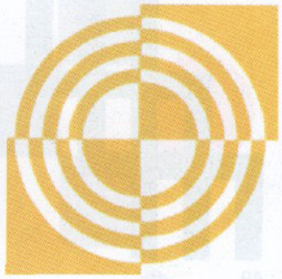

48

45.

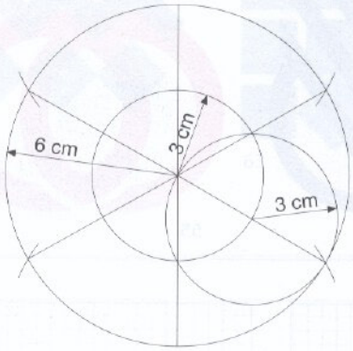

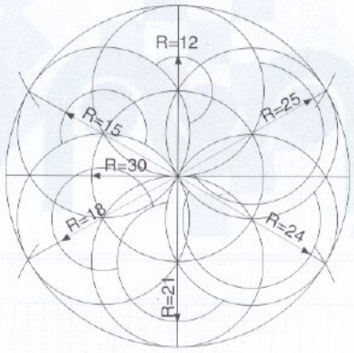

Rotazione di anelli
diametro 12 cm

- Su un foglio in formato A4 traccia al centro una circonferenza di r = 6 cm, dividila in sei parti uguali, traccia i diametri.
- Traccia la circonferenza concentrica di r = 3 cm.
- Centra nei punti di intersezione e traccia le sei circonferenze inscritte, sempre con r = 3 cm.
- Centra nei punti di intersezione variando la misura del raggio (figura) e descrivi le altre sei circonferenze.
- Cancella le linee nascoste e ripassa in colore le linee che restano in vista.

46.

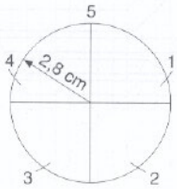

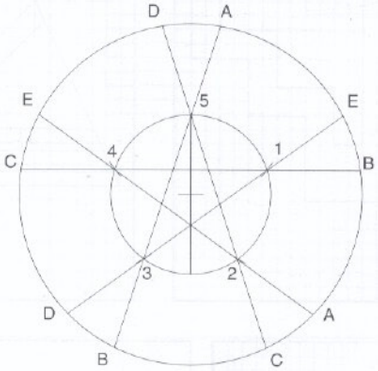

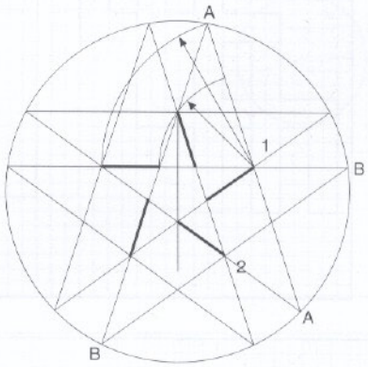

Rotazione a 5 bracci
diametro 12 cm

- Su un foglio in formato A4 traccia al centro una circonferenza di r = 2,8 cm. Dividila in 5 parti uguali.
- Traccia la circonferenza concentrica di R = 6 cm. Unisci i punti che formano la stella a cinque punte, prolungando le rette fino ad incontrare la seconda circonferenza.
- Unisci i punti che nella figura hanno uguale lettera: A con A passando per 1, B con B passando per 2, ecc. Centra il compasso nei vertici della stella e traccia gli archi che completano la figura.

47.

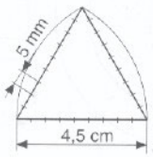

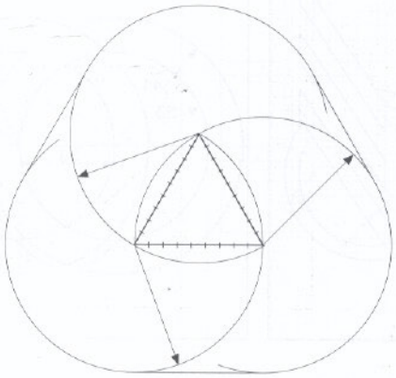

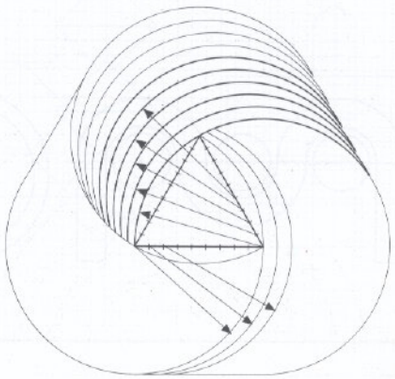

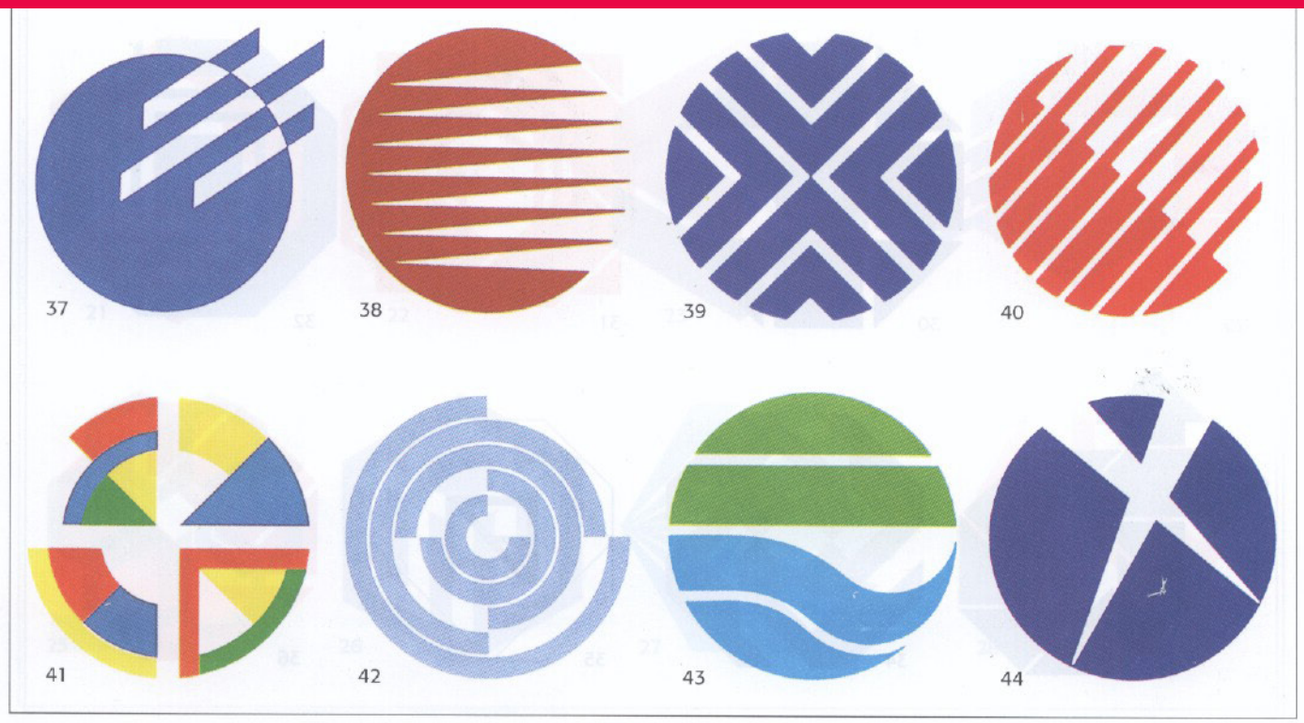

Marchio «Pura Lana Vergine»
larghezza 13,5 cm

- Su un foglio in formato A4 disegna al centro un triangolo equilatero di lato = 4,5 cm. Dividi i lati in segmenti di 5 mm.
- Centra il compasso nei vertici del triangolo, con apertura *uguale al lato*, e traccia i tre archi esterni. Unisci gli archi con le rette tangenti, per delimitare il perimetro della figura.
- Traccia i 24 archi rimanenti facendo centro nei trattini, sempre con apertura uguale al lato.

37
38
39
40
41
42
43
44

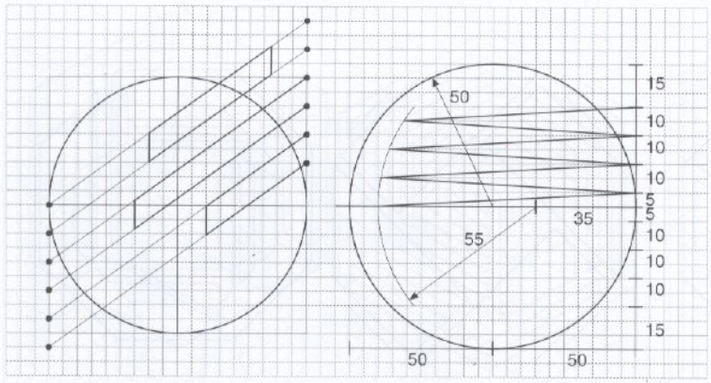
50
55
35
15
10
10
10
5
5
10
10
10
15
50
50

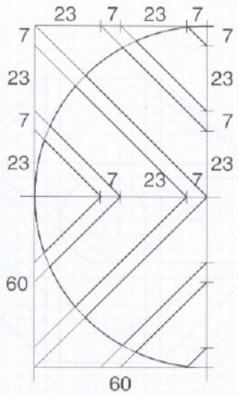
23
7
23
7
7
23
7
23
7
23
7
23
7
23
60
60

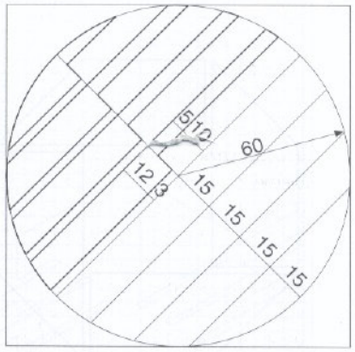
5
12
60
12
3
15
15
15
15

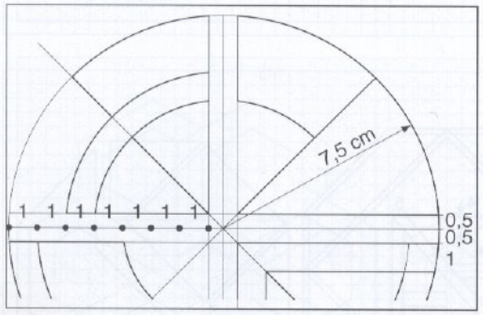
7,5 cm
1 1 1 1 1 1 1
0,5
0,5
1

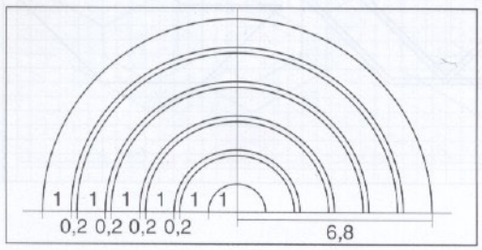
1 1 1 1 1 1
0,2 0,2 0,2 0,2
6,8

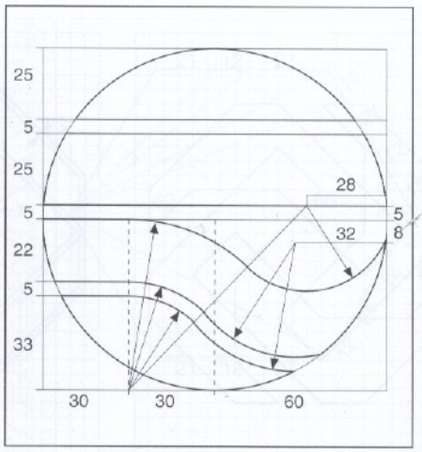
25
5
25
5
22
5
33
28
5
8
32
30
30
60

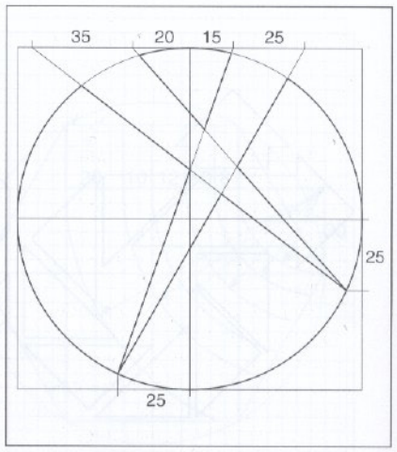
35
20
15
25
25
25

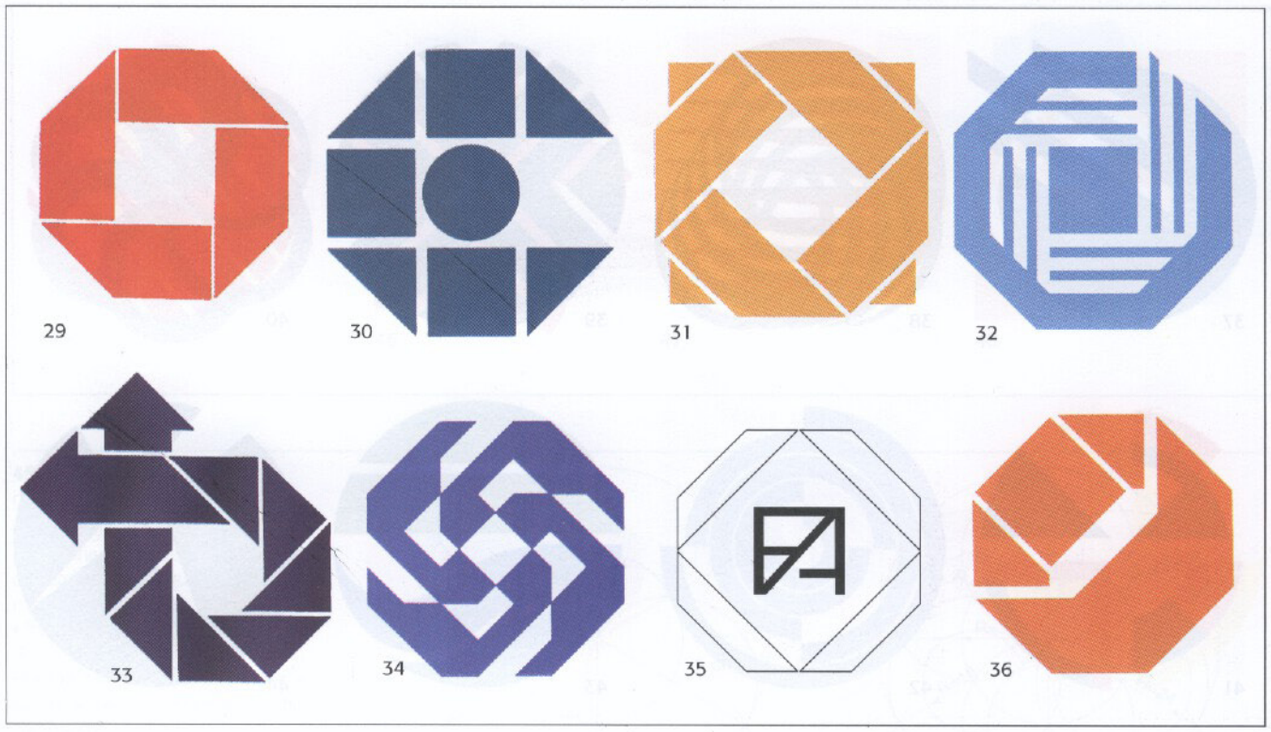
29
30
31
32
33
34
35
36

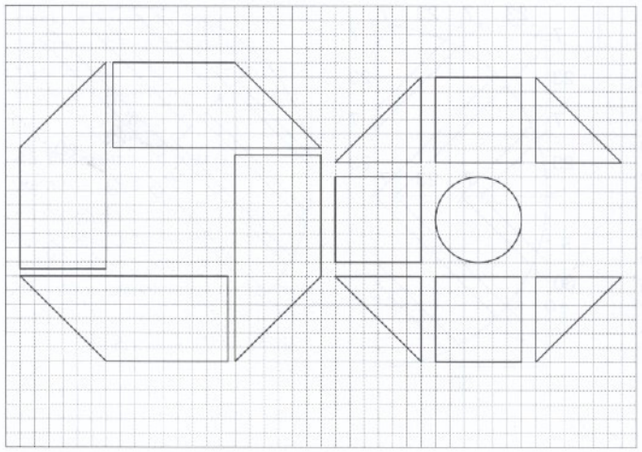

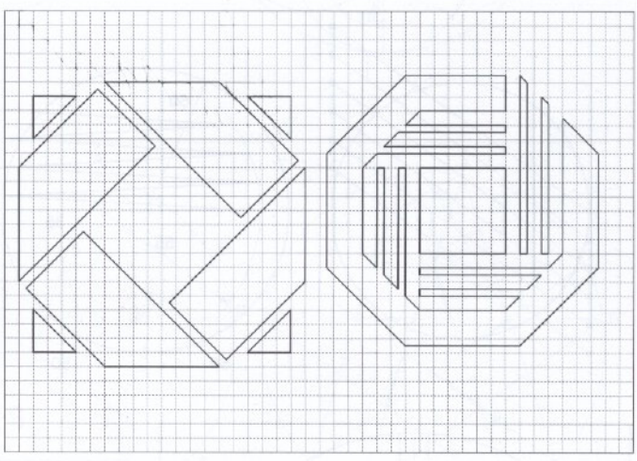

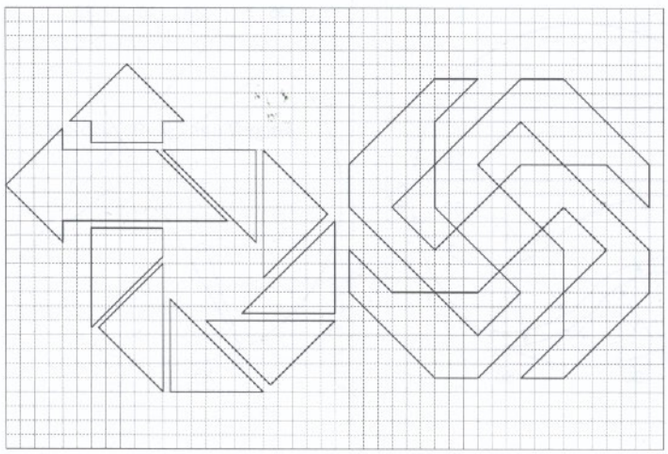

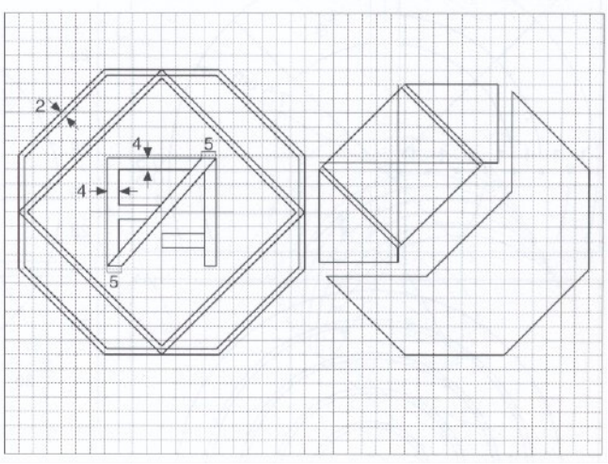
2
4
5
4
5

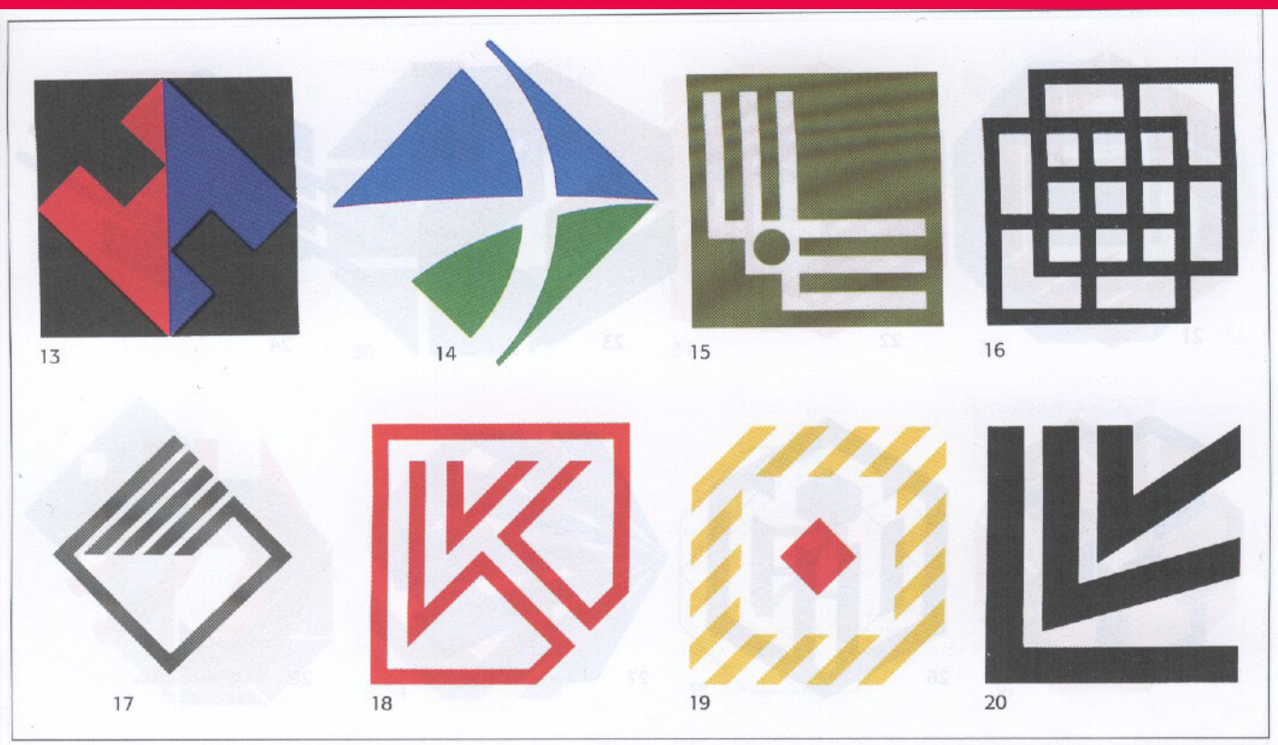
13
14
15
16
17
18
19
20

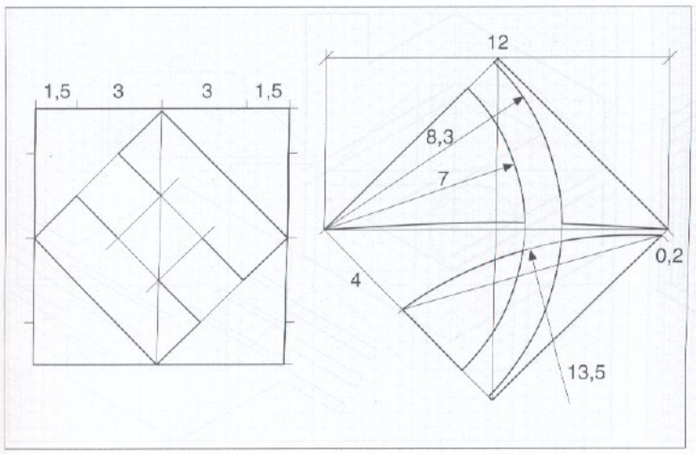
1,5
3
3
1,5
12
8,3
7
0,2
4
13,5

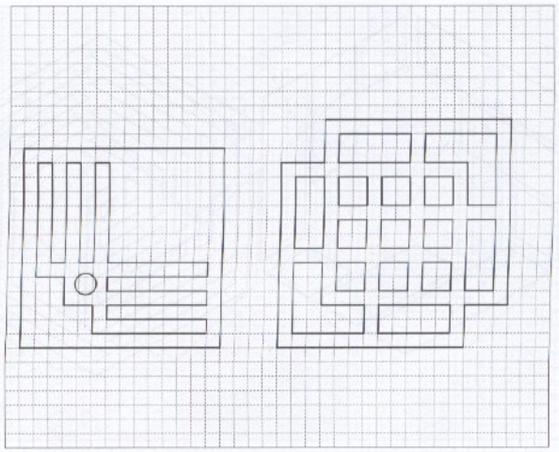

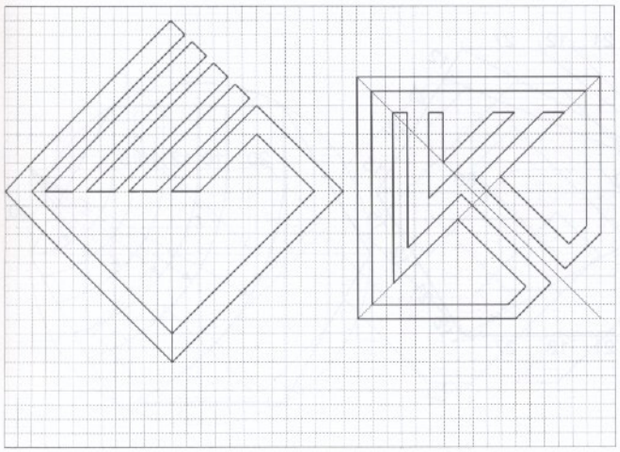

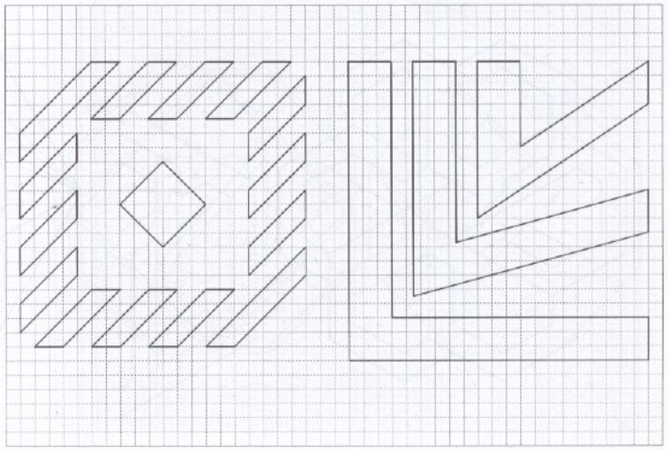

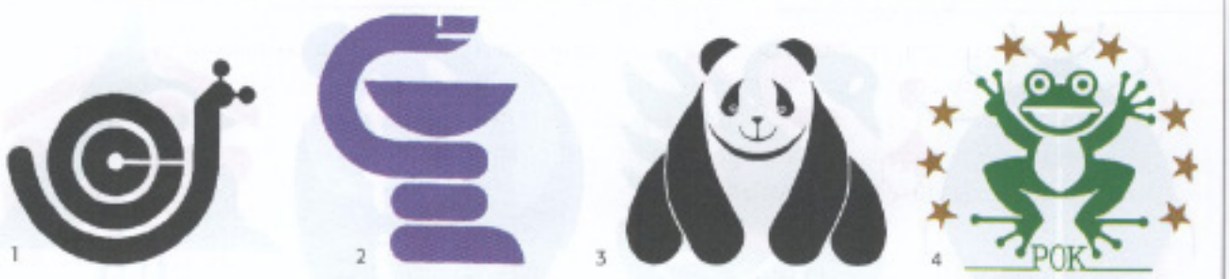

1
a) Panificio
b) Hideo Yamao
c) Baron
d) 1991 Tokio

2
a) Laboratori farmaceutici
b) Josep Ribera
c) Farmacia Soler
d) 1980 Spagna

3
a) Alimentari
b) Michalina Cieslikowska
c) Panda
d) 1991 Sidney - Australia

4
a) Rock Festival
b) Nicolay Pecareff
c) «Orbita» - Sofia
d) 1989 Bulgaria

1. Chiocciola
(esempio di marchio che si può riprodurre facilmente con riga e compasso)
Prima figura
• Su un foglio a quadretti di 5 mm disegna una cornice quadrata di lato 12 cm, traccia gli assi.
• Traccia le circonferenze indicate, e i due archi nel quadrante inferiore.
Seconda figura
• Punta il compasso sul mezzo quadretto sopra il centro (2,5 mm) e traccia i due archi che formano la coda, che risulterà allontanarsi dai cerchi vicini.
• Traccia i cerchietti della testa e delle antenne.
• Traccia due rette parallele molto vicine (4 mm) a cavallo dell'asse orizzontale.

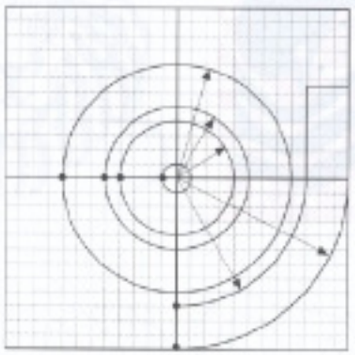

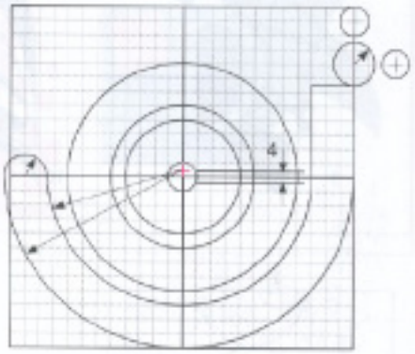

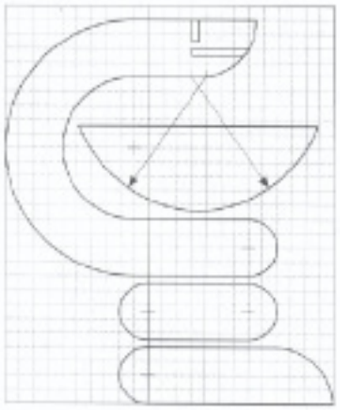

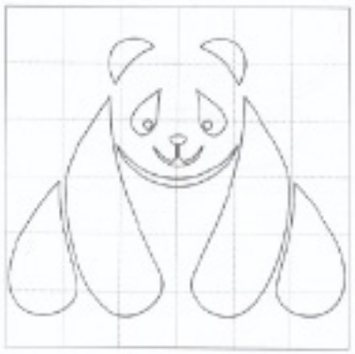

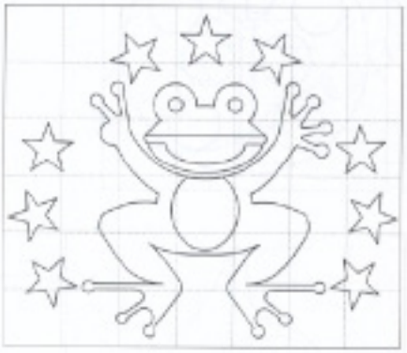

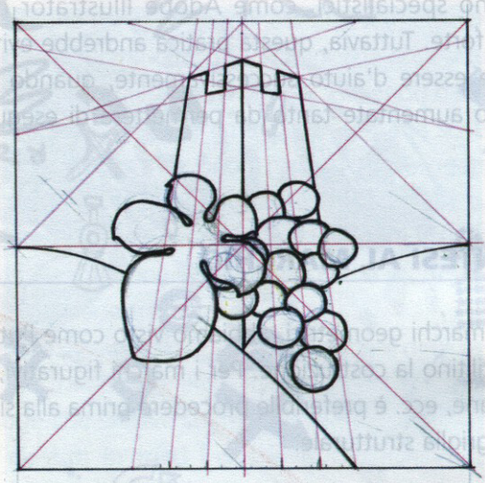

costruzione geometrica

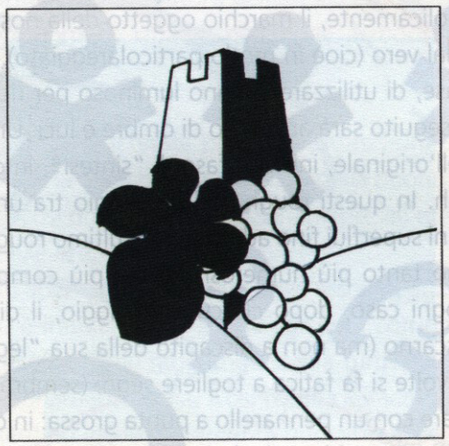

layout

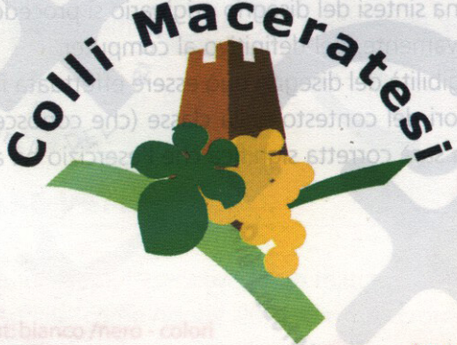

finish layout